… A CLOSED CURVED LINE	WHERE IS THE CIRCUMFERENCE? 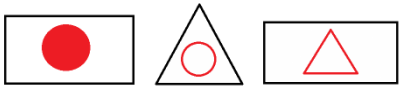	IS IN THE 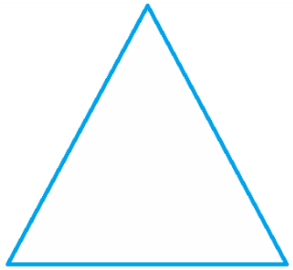	TWO PARALLEL LINES …
… NEVER MEET	A POLYGON WITH 3 SIDES	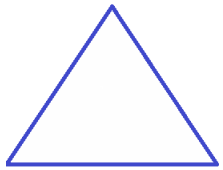	HOW MANY DEGREES IS AN OBTUSE ANGLE?
MORE THAN 90° AND LESS THAN 180°	WHO IS EATING A CIRCLE? 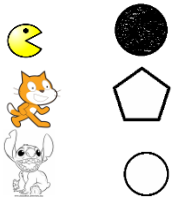	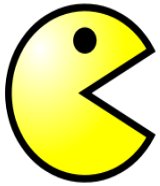	HOW MANY DEGREES IS AN ACUTE ANGLE?

LESS THAN 90°	**WHAT IS THE PARALLELOGRAM?** 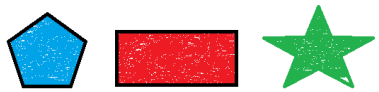	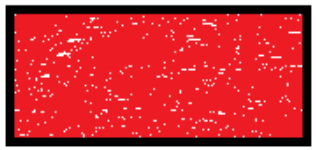	**THE ARC IS ...**
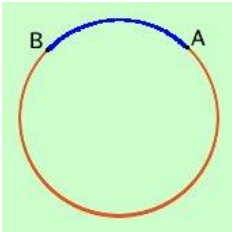	**THE RADIUS IS .....**	**... HALF DIAMETER**	**A CIRCUMFERENCE IS .....**